WREN SIGNPOSTS

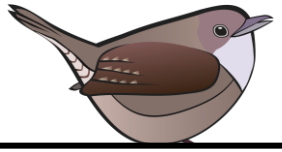

CREATIVE

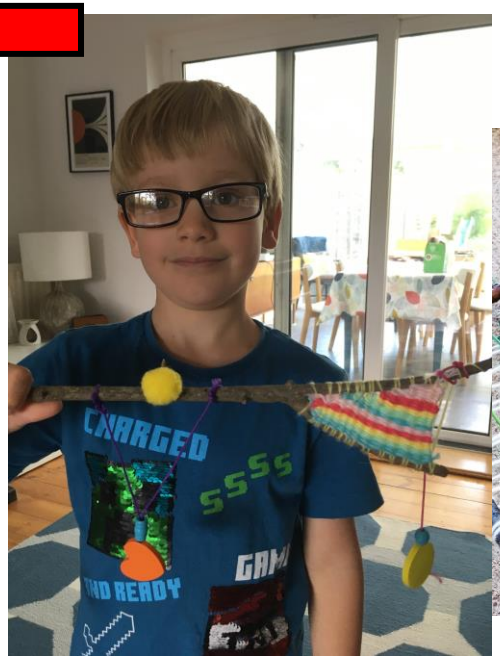

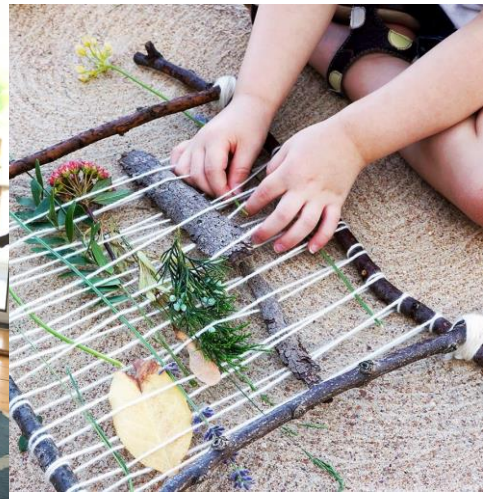

I am handing over to Sam for today's creative task.

Hello Wren Class
I think we should do some stick weaving.
All you need is a Y shaped stick and some wool or ribbons or fabric.
Here is a short video on how to make a loom.
https://www.youtube.com/watch?v=u9lUuNK2HyI

Tomorrow, we have a super idea from Poppy. ☺

MUSIC

Head over to Charanga for some more music lessons.

ENGLISH

L.O.: to write a poem

Today, we are going to write a poem. We will use the alphabet for structure and you can choose if your poem rhymes.

Example:

A – angrily swooping on an innocent town,
B – breathing fire on the princess' gown.
C – catching cattle in jagged claws,
D – deafening villagers with mighty roars.

MATHS – L.O.: to use a tally chart.

Today we are going to recap using tally charts.
Use the picture to complete the tally chart and answer the questions.
Game to support reading tally charts:

https://www.softschools.com/math/data_analysis/tally_chart/
I have also included some reasoning and problem solving questions.

QUICK MATHS

Show me how to divide 16 by 4. You choose the method.
Remember to show your working.

READING

The Boy Who Grew Dragons by Andy Shepherd. If you have a copy at home please read Chapter 6. If not watch the video below:
https://www.youtube.com/watch?v=ZDqnokxJNMM

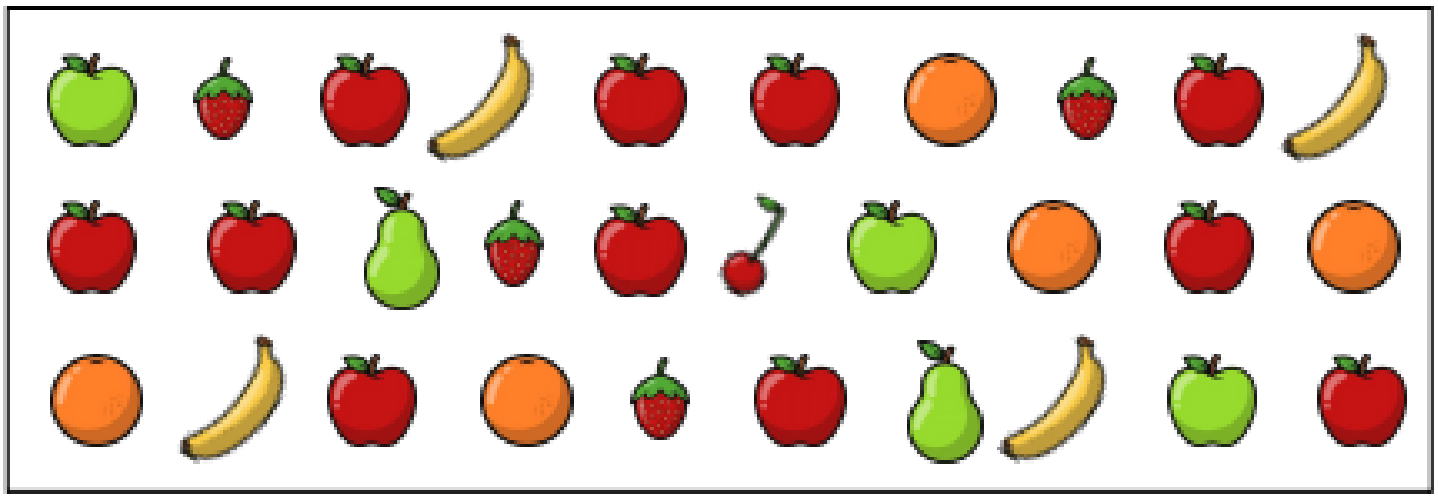

Children were asked what their favourite fruit was. The answers are shown below:

Use the fruit above to complete the tally chart:

Fruit	Tally	Total

1. Which fruit was the most popular? _____
2. Which fruit was the least popular? _____
3. How many more red apples than green? _____
4. How many people were surveyed altogether? _____
5.

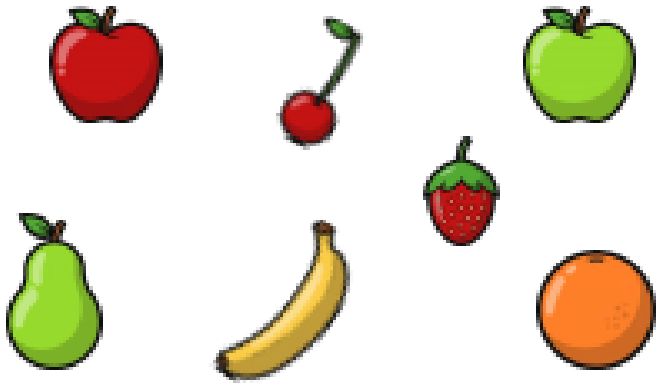

Order fruits from most to least popular: 1. _____

2. _____
3. _____
4. _____
5. _____
6. _____
7. _____

Class A and Class B were asked what their favourite zoo animal was.
Here are the results:

Class A

Animal	Tally
Lion	卌 卌 |||
Elephant	卌 卌 卌
Giraffe	卌 卌 |

Class B

Animal	Tally
Lion	卌 卌 |
Elephant	卌 卌 卌
Giraffe	卌 卌 |||

What is the same?

What is different?

20 children were asked their favourite pizza topping. Complete the rest of the tally chart.

Topping	Tally	Total
Cheese		
Ham	卌 |	6
Pepperoni	卌 ||	7

How many children like the topping cheese?

Spot the mistake. Explain your answer.

Transport	Tally	Total
Car	卌 卌 卌 |||	13
Bus	卌 卌 卌 |||	14
Walk	卌 卌 卌 卌 |||	23
Cycle	卌 |||	8

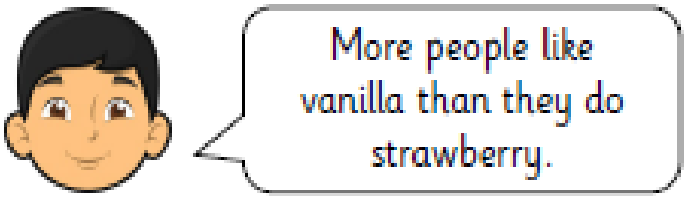

Complete the tally chart.

Is Che correct?

If not, what mistake could Che have made?

Flavour	Tally	Total
Vanilla	卌 卌 卌 卌 |||	
Strawberry	卌 卌 卌 卌 ||||	
Mint	卌 卌 卌 ||||	
Coffee	卌 卌 卌 |	

Use the clues to complete the tally chart.

- There are 50 in total.
- There are 8 more bananas than cherries.
- There are 4 fewer grapes than bananas.
- There are 2 more oranges than grapes.

Fruit	Tally	Total
Banana		
Cherry		7
Orange		
Grapes		
Peach	||||	

Other activities:

- Write some questions about Chapters 1-5 of The Boy Who Grew Dragons. We can share these with your friends.
- Make dinner (with an adult) for your family.
- Find out about an inspirational person. Maybe they are a member of your family, a friend or someone famous.
- Go to Zoo School with ZSL https://www.zsl.org/learning-resources#ks1
- Choose a book with a dragon in and write a book review for a website display of our dragon tails.
- STEM: Making Music – A kazoo is a simple wind instrument that creates a humming sound. Take a cardboard tube and cover the end with greaseproof paper held on with an elastic band. Make a hold in the tube close to the elastic band. Now hum down the tube from the open end. What can you hear? What is making the sound?
- Harry Potter quizzes - https://www.wizardingworld.com/collections/first-year-challenges

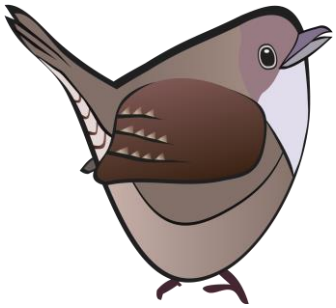

Choose the tasks you enjoy. Aiming to complete 3 of these tasks is a successful day! Ask a parent to email your work for Miss Cole to have a look at or share your work on Starz.